Creating Tables and Graphs of Ratios

Name:

Solve each problem.

1)

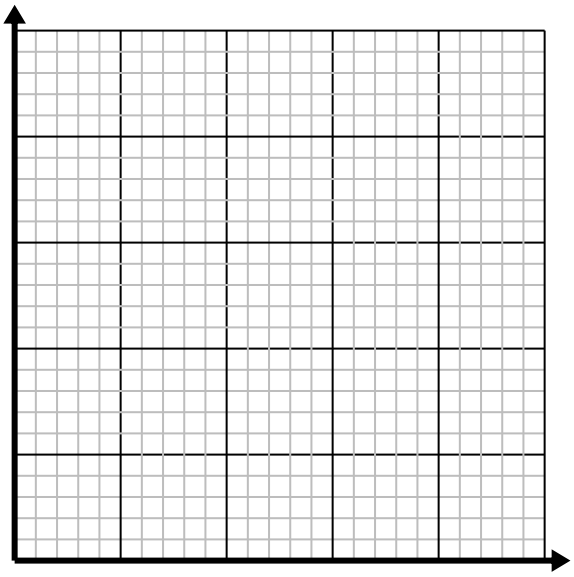

For every cup of flour 4 batches of cookies can be made.

Create a table showing the batches of cookies that can be made with up to 5 cups of flour, then plot the values on the coordinate plane.

2)

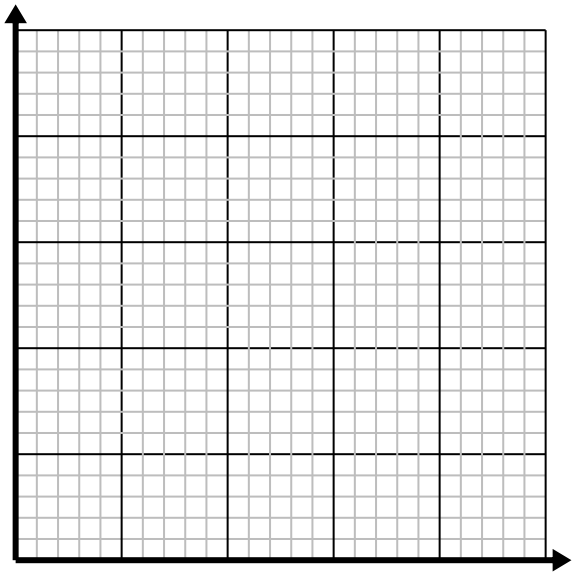

Every box of candy has 6 pieces of candy.

Create a table showing the pieces of candy in up to 5 boxes, then plot the values on the coordinate plane.

3)

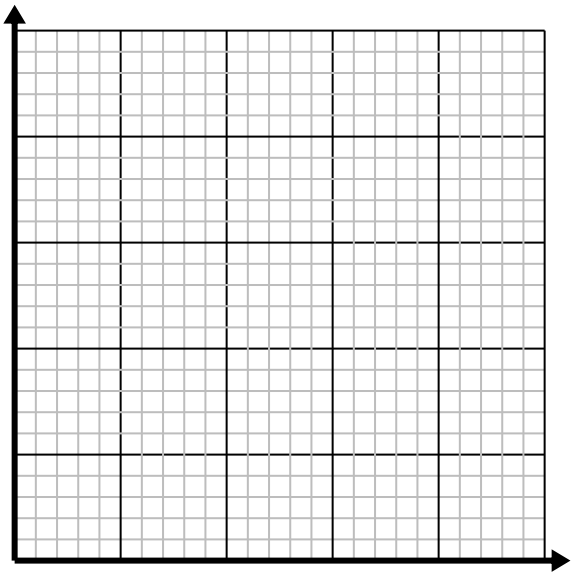

Every piece of chicken costs $1.00.

Create a table showing the price for up to 5 pieces of chicken, then plot the values on the coordinate plane.

4)

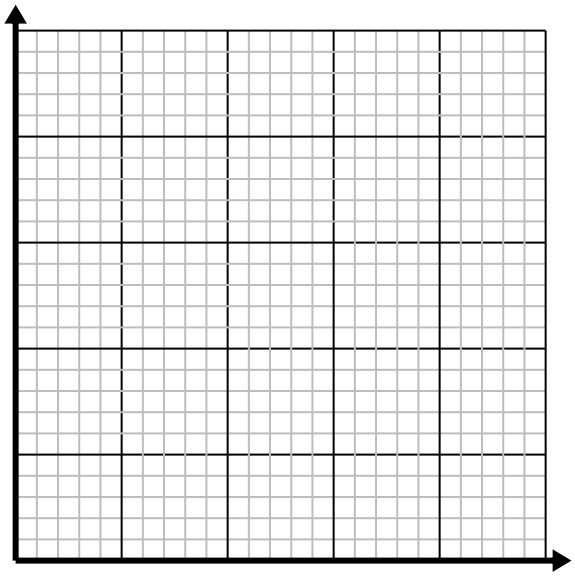

For every lawn mowed $4 are earned.

Create a table showing the money earned for mowing up to 5 lawns, then plot the values on the coordinate plane.

1-4	75	50	25	0

Solve each problem.

1)

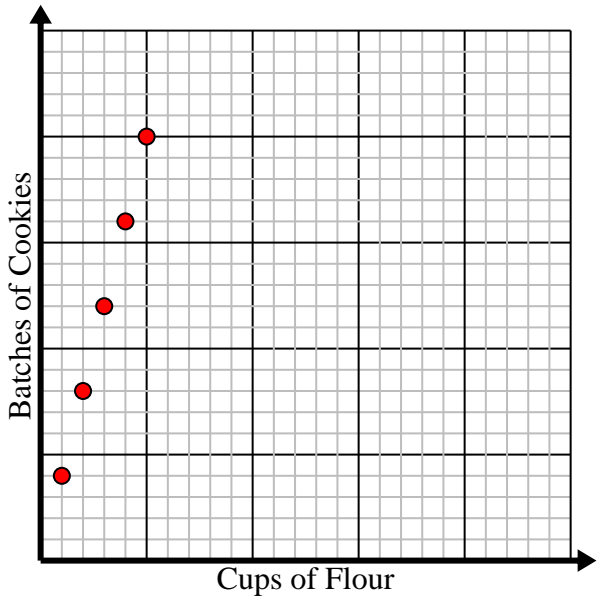

For every cup of flour 4 batches of cookies can be made.

Create a table showing the batches of cookies that can be made with up to 5 cups of flour, then plot the values on the coordinate plane.

Cups of Flour	1	2	3	4	5
Batches of Cookies	4	8	12	16	20

2)

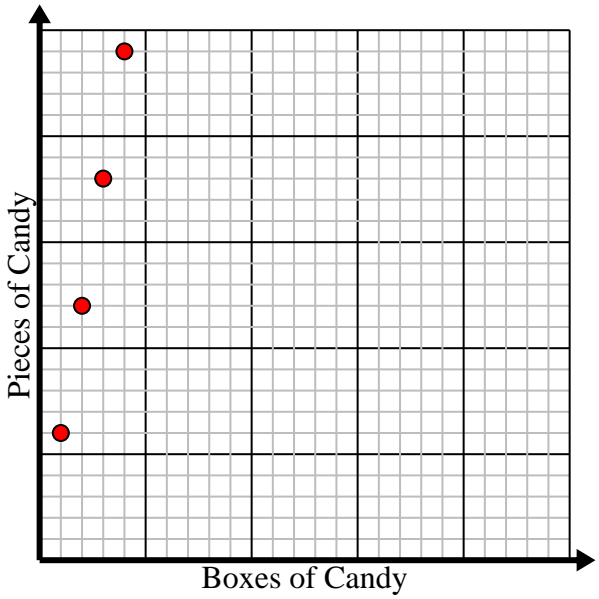

Every box of candy has 6 pieces of candy.

Create a table showing the pieces of candy in up to 5 boxes, then plot the values on the coordinate plane.

Boxes of Candy	1	2	3	4	5
Pieces of Candy	6	12	18	24	30

3)

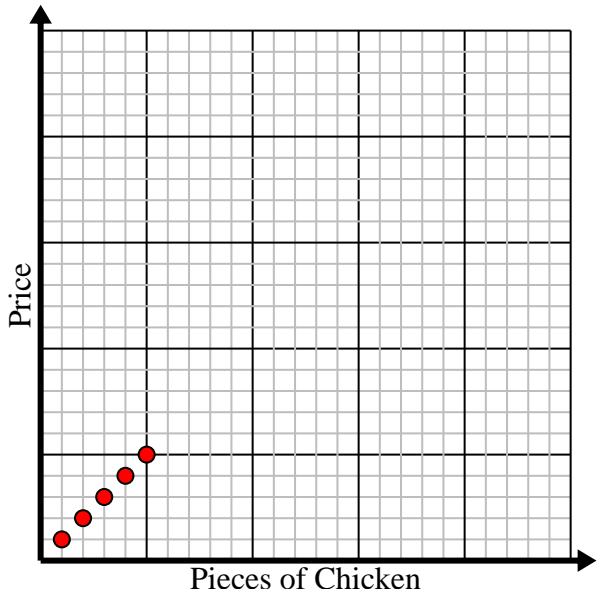

Every piece of chicken costs $1.00.

Create a table showing the price for up to 5 pieces of chicken, then plot the values on the coordinate plane.

Pieces of Chicken	1	2	3	4	5
Price	1	2	3	4	5

4)

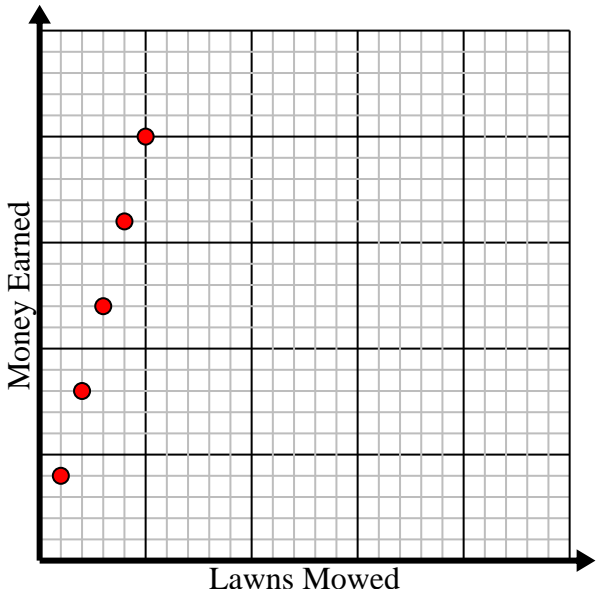

For every lawn mowed $4 are earned.

Create a table showing the money earned for mowing up to 5 lawns, then plot the values on the coordinate plane.

Lawns Mowed	1	2	3	4	5
Money Earned	4	8	12	16	20

Solve each problem.

1)

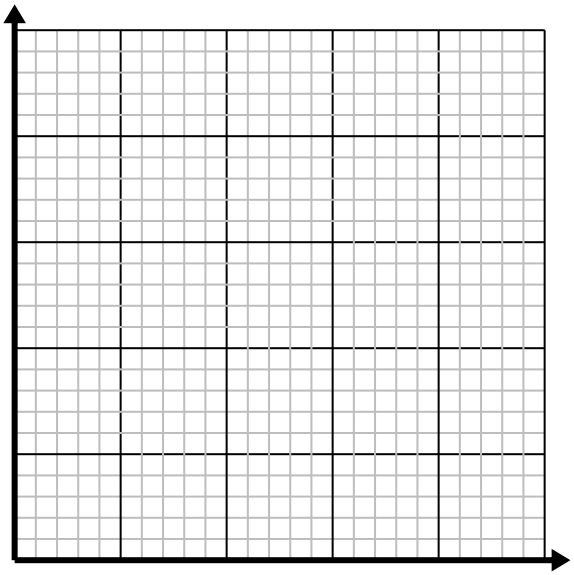

Every glass of lemonade requires 6 lemons.

Create a table showing the glasses of lemonade made using up to 5 lemons, then plot the values on the coordinate plane.

2)

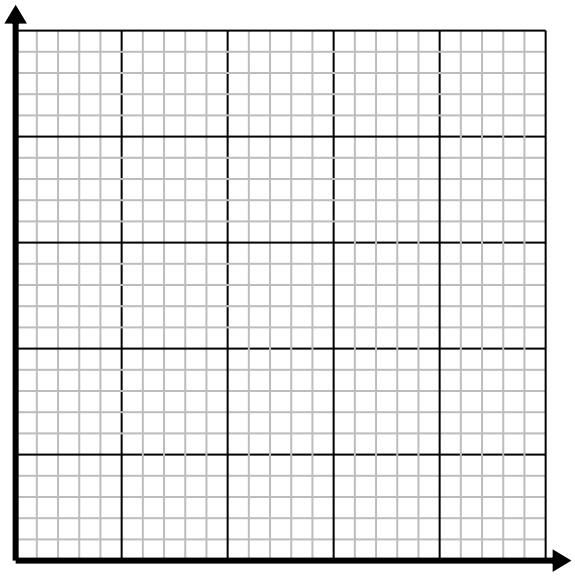

For every cup of flour 2 batches of cookies can be made.

Create a table showing the batches of cookies that can be made with up to 5 cups of flour, then plot the values on the coordinate plane.

3)

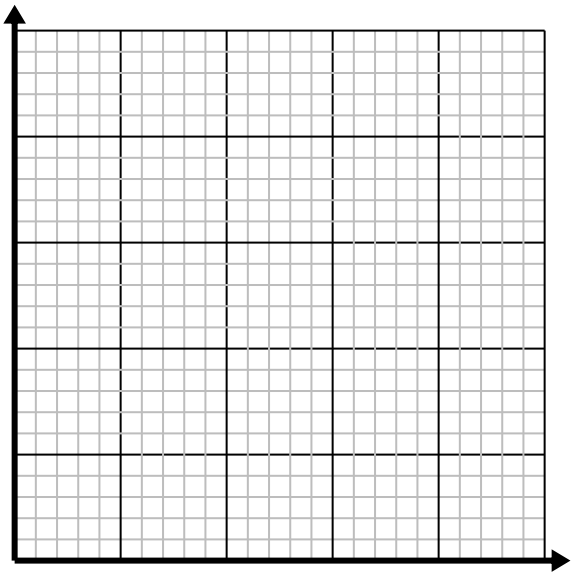

Every piece of chicken costs $1.50.

Create a table showing the price for up to 5 pieces of chicken, then plot the values on the coordinate plane.

4)

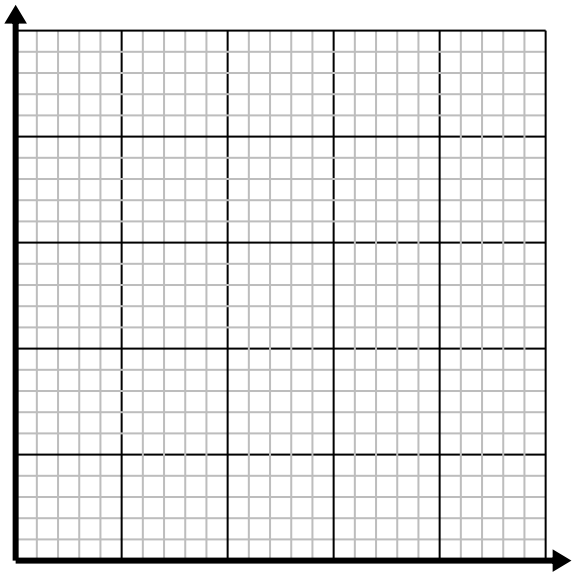

For every lawn mowed $3 are earned.

Create a table showing the money earned for mowing up to 5 lawns, then plot the values on the coordinate plane.

1-4	75	50	25	0

Solve each problem.

1)

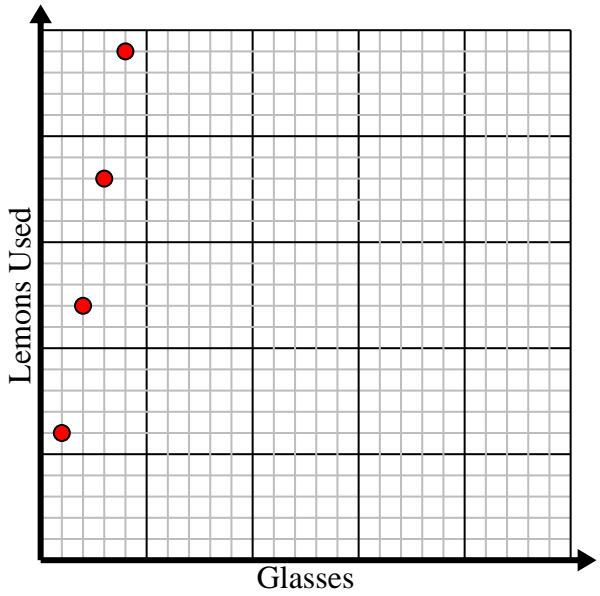

Every glass of lemonade requires 6 lemons.

Create a table showing the glasses of lemonade made using up to 5 lemons, then plot the values on the coordinate plane.

Glasses	1	2	3	4	5
Lemons Used	6	12	18	24	30

2)

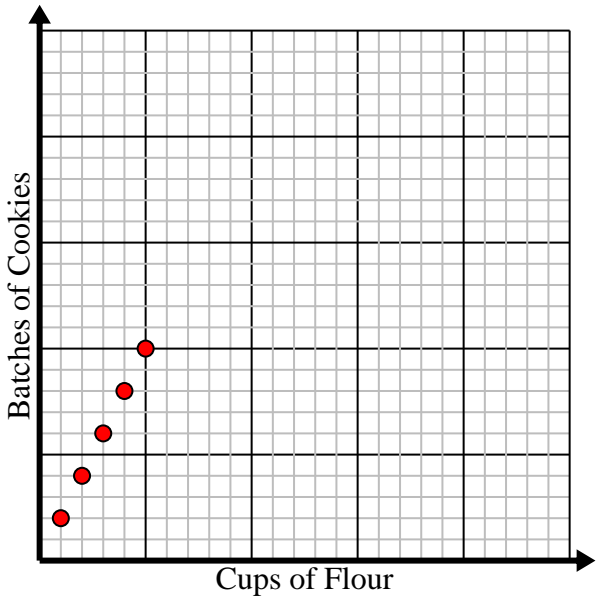

For every cup of flour 2 batches of cookies can be made.

Create a table showing the batches of cookies that can be made with up to 5 cups of flour, then plot the values on the coordinate plane.

Cups of Flour	1	2	3	4	5
Batches of Cookies	2	4	6	8	10

3)

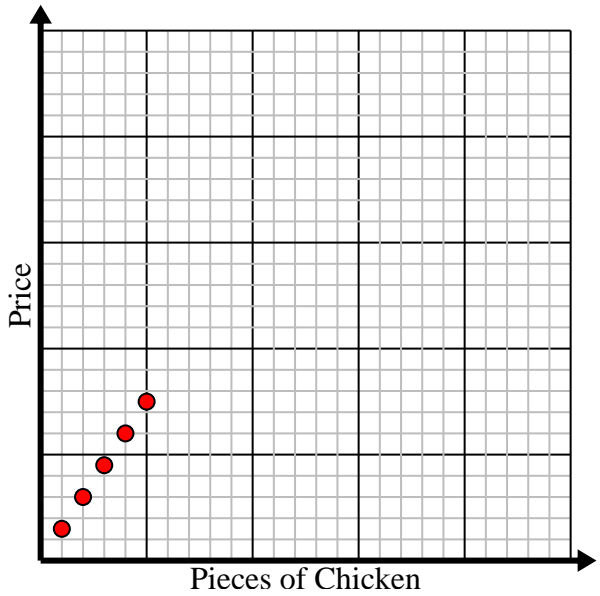

Every piece of chicken costs $1.50.

Create a table showing the price for up to 5 pieces of chicken, then plot the values on the coordinate plane.

Pieces of Chicken	1	2	3	4	5
Price	1.5	3	4.5	6	7.5

4)

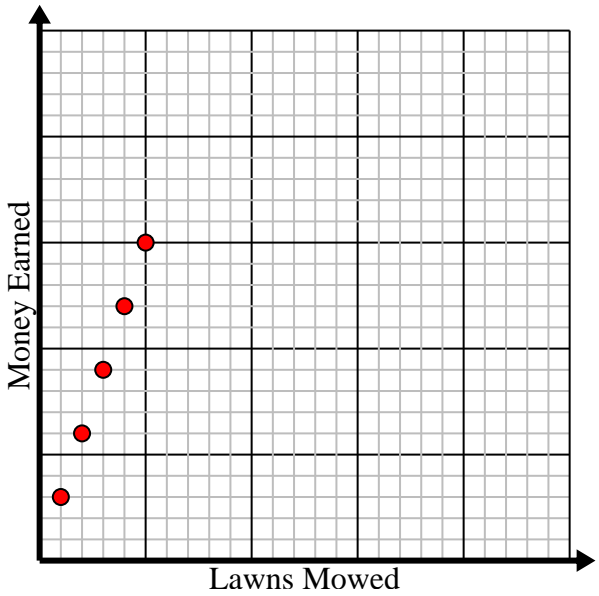

For every lawn mowed $3 are earned.

Create a table showing the money earned for mowing up to 5 lawns, then plot the values on the coordinate plane.

Lawns Mowed	1	2	3	4	5
Money Earned	3	6	9	12	15

1-4	75	50	25	0

Solve each problem.

1)

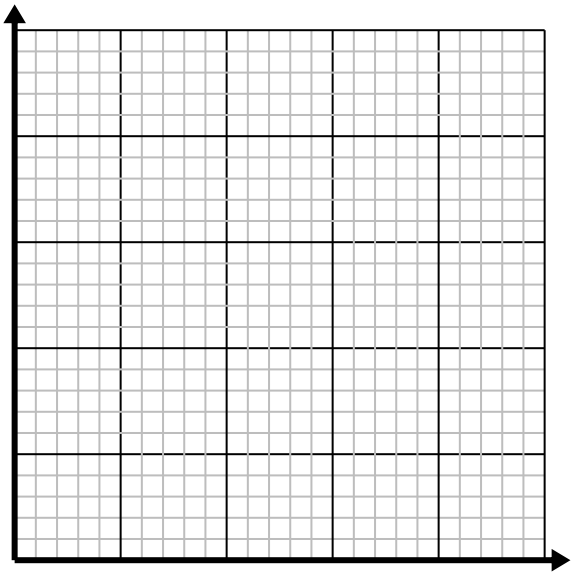

For every lawn mowed $6 are earned.

Create a table showing the money earned for mowing up to 5 lawns, then plot the values on the coordinate plane.

2)

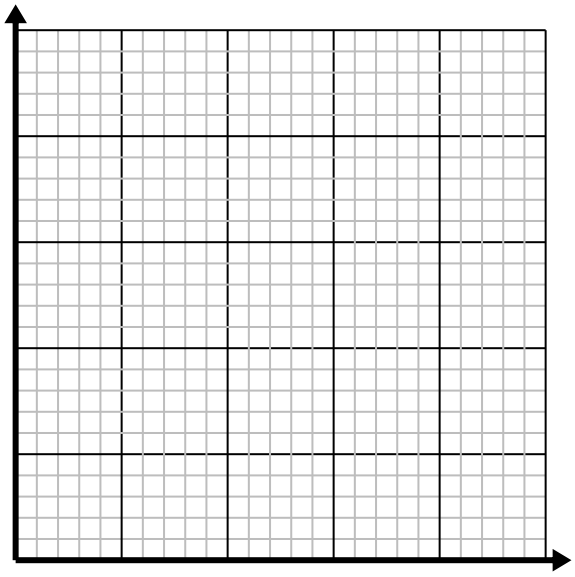

Every glass of lemonade requires 3 lemons.

Create a table showing the glasses of lemonade made using up to 5 lemons, then plot the values on the coordinate plane.

3)

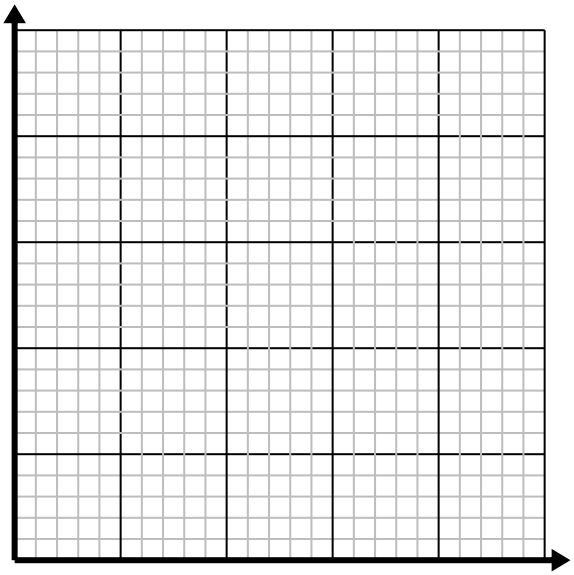

Every piece of chicken costs $2.00.

Create a table showing the price for up to 5 pieces of chicken, then plot the values on the coordinate plane.

4)

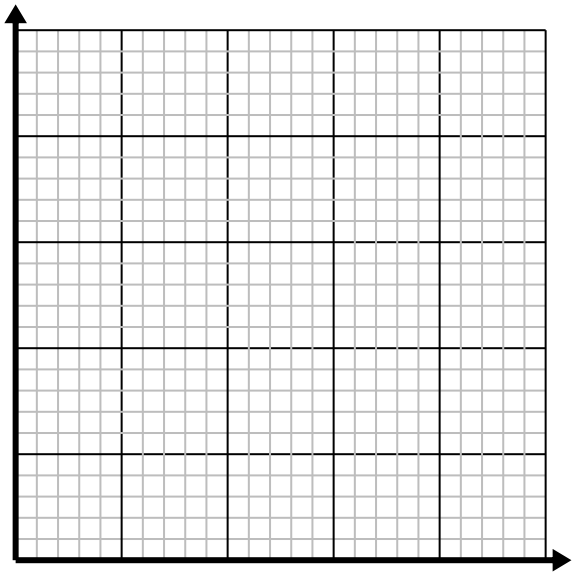

Every box of candy has 2 pieces of candy.

Create a table showing the pieces of candy in up to 5 boxes, then plot the values on the coordinate plane.

1-4	75	50	25	0

Solve each problem.

1)

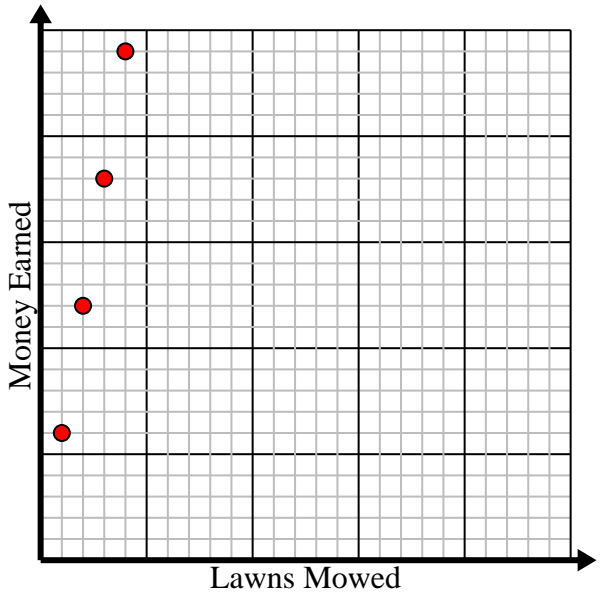

For every lawn mowed $6 are earned.

Create a table showing the money earned for mowing up to 5 lawns, then plot the values on the coordinate plane.

Lawns Mowed	1	2	3	4	5
Money Earned	6	12	18	24	30

2)

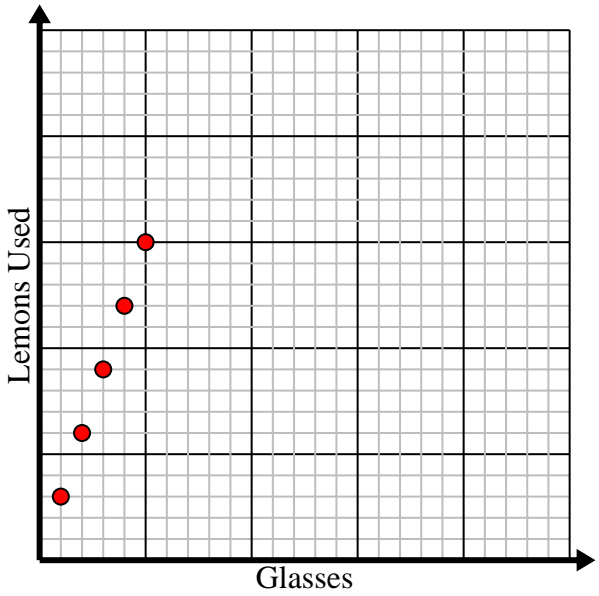

Every glass of lemonade requires 3 lemons.

Create a table showing the glasses of lemonade made using up to 5 lemons, then plot the values on the coordinate plane.

Glasses	1	2	3	4	5
Lemons Used	3	6	9	12	15

3)

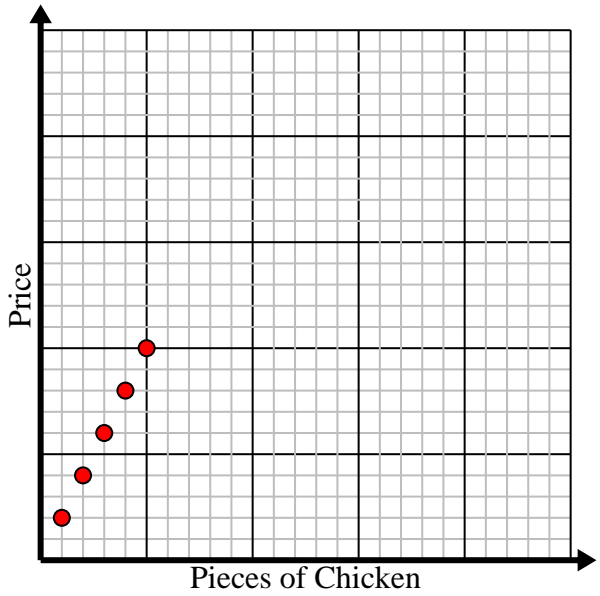

Every piece of chicken costs $2.00.

Create a table showing the price for up to 5 pieces of chicken, then plot the values on the coordinate plane.

Pieces of Chicken	1	2	3	4	5
Price	2	4	6	8	10

4)

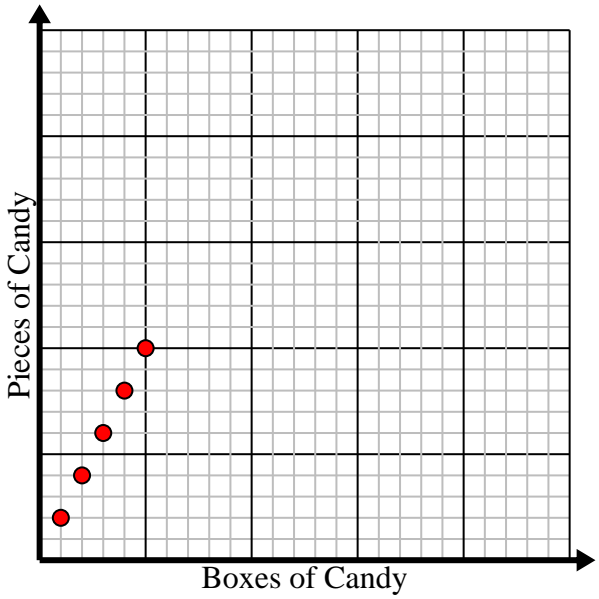

Every box of candy has 2 pieces of candy.

Create a table showing the pieces of candy in up to 5 boxes, then plot the values on the coordinate plane.

Boxes of Candy	1	2	3	4	5
Pieces of Candy	2	4	6	8	10

1-4	75	50	25	0

Solve each problem.

1)

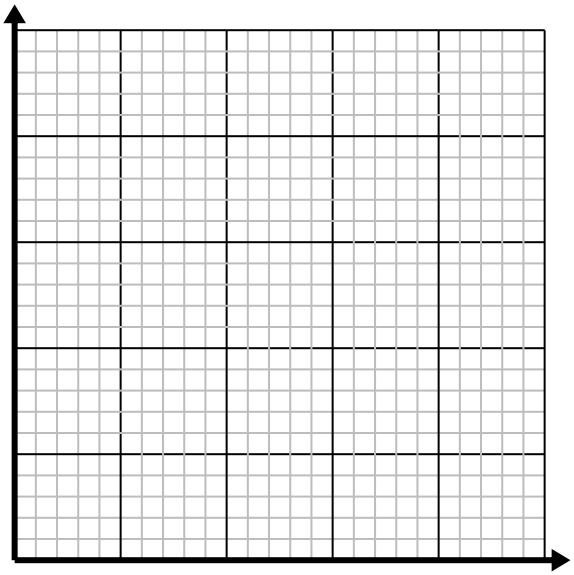

Every box of candy has 6 pieces of candy.

Create a table showing the pieces of candy in up to 5 boxes, then plot the values on the coordinate plane.

2)

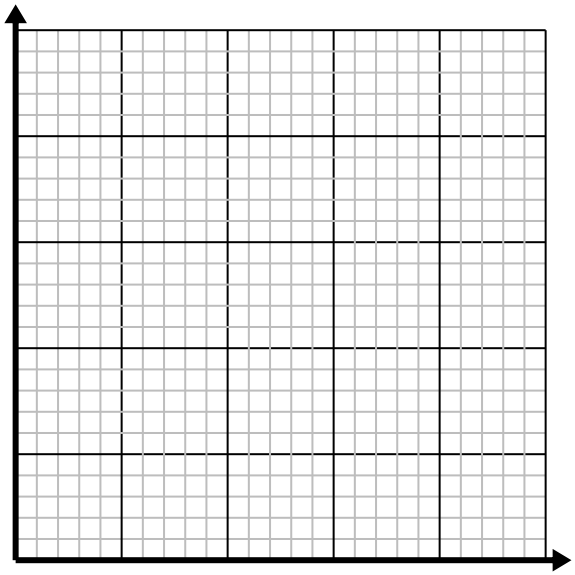

For every lawn mowed $4 are earned.

Create a table showing the money earned for mowing up to 5 lawns, then plot the values on the coordinate plane.

3)

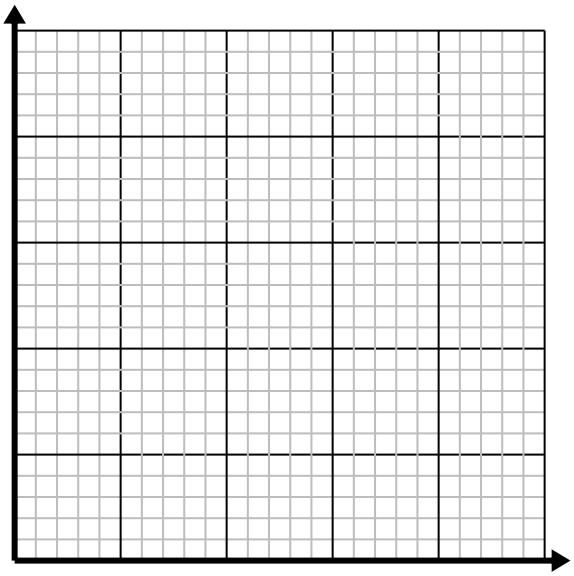

For every cup of flour 2 batches of cookies can be made.

Create a table showing the batches of cookies that can be made with up to 5 cups of flour, then plot the values on the coordinate plane.

4)

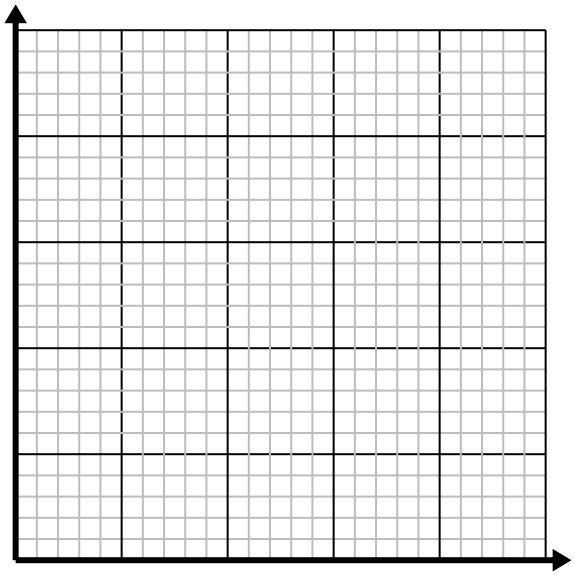

For every enemy defeated 3 points are earned.

Create a table showing the points earned for destroying up to 5 enemies, then plot the values on the coordinate plane.

1-4	75	50	25	0

Solve each problem.

1)

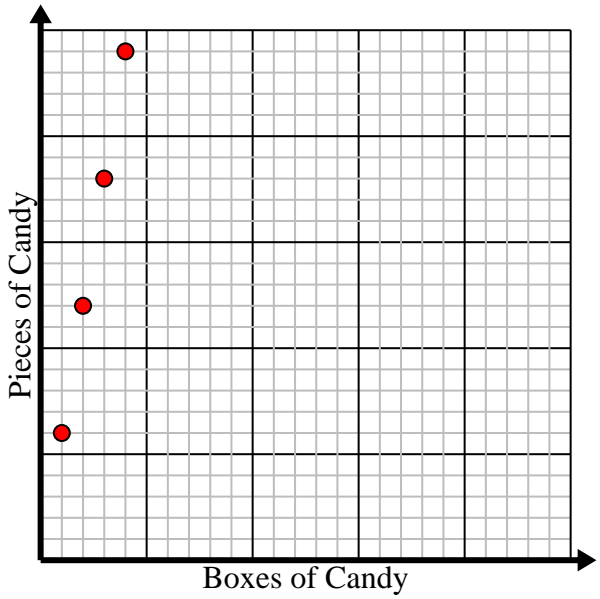

Every box of candy has 6 pieces of candy.

Create a table showing the pieces of candy in up to 5 boxes, then plot the values on the coordinate plane.

Boxes of Candy	1	2	3	4	5
Pieces of Candy	6	12	18	24	30

2)

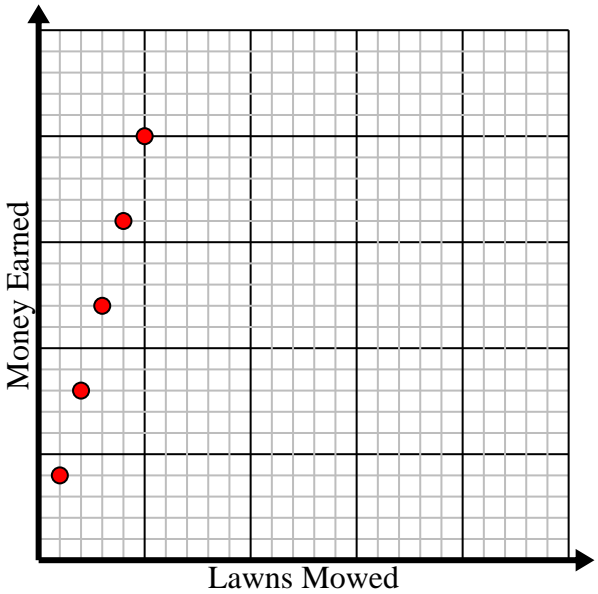

For every lawn mowed $4 are earned.

Create a table showing the money earned for mowing up to 5 lawns, then plot the values on the coordinate plane.

Lawns Mowed	1	2	3	4	5
Money Earned	4	8	12	16	20

3)

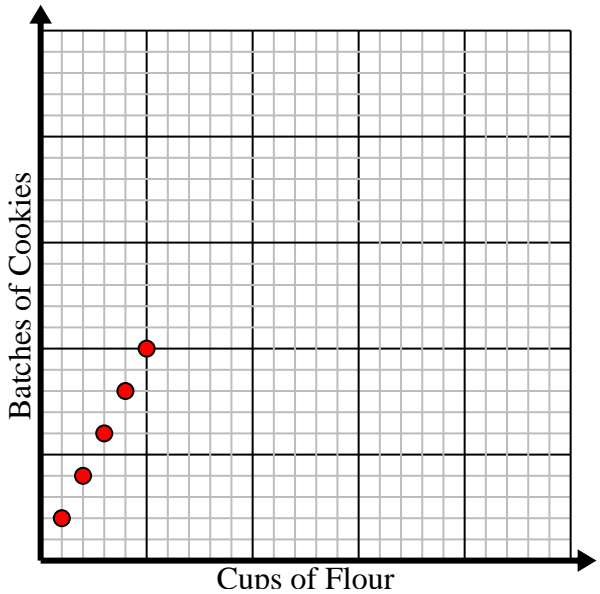

For every cup of flour 2 batches of cookies can be made.

Create a table showing the batches of cookies that can be made with up to 5 cups of flour, then plot the values on the coordinate plane.

Cups of Flour	1	2	3	4	5
Batches of Cookies	2	4	6	8	10

4)

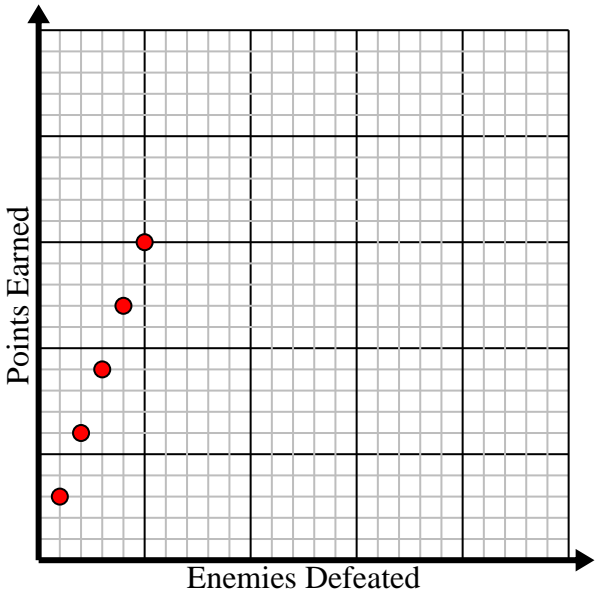

For every enemy defeated 3 points are earned.

Create a table showing the points earned for destroying up to 5 enemies, then plot the values on the coordinate plane.

Enemies Defeated	1	2	3	4	5
Points Earned	3	6	9	12	15

1-4	75	50	25	0

Solve each problem.

1)

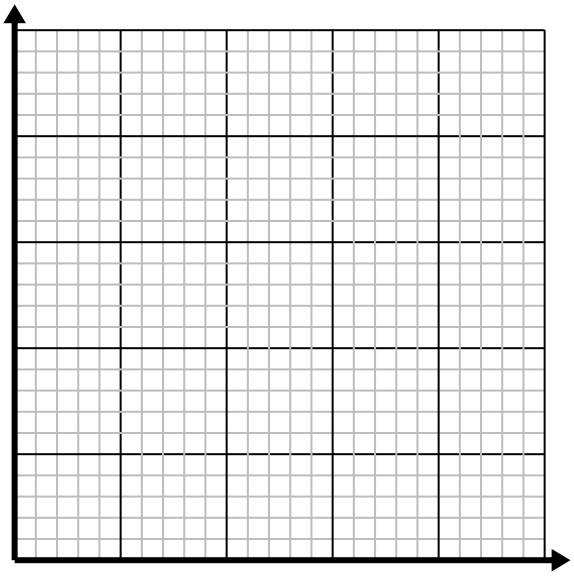

For every enemy defeated 6 points are earned.

Create a table showing the points earned for destroying up to 5 enemies, then plot the values on the coordinate plane.

2)

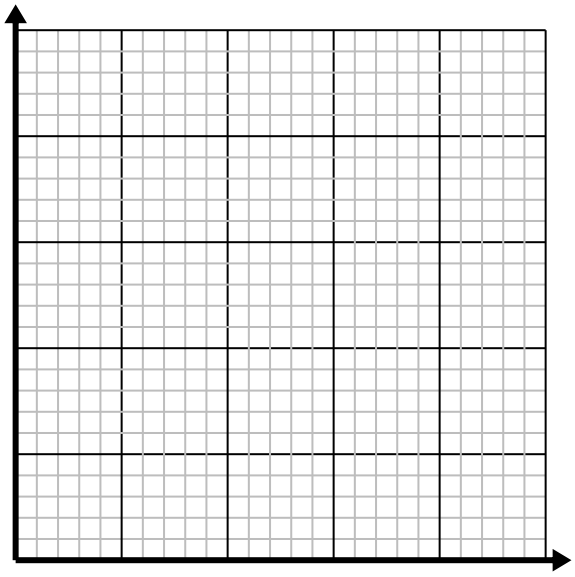

Every minute 6 books are printed.

Create a table showing the books printed over the course of 5 minutes, then plot the values on the coordinate plane.

3)

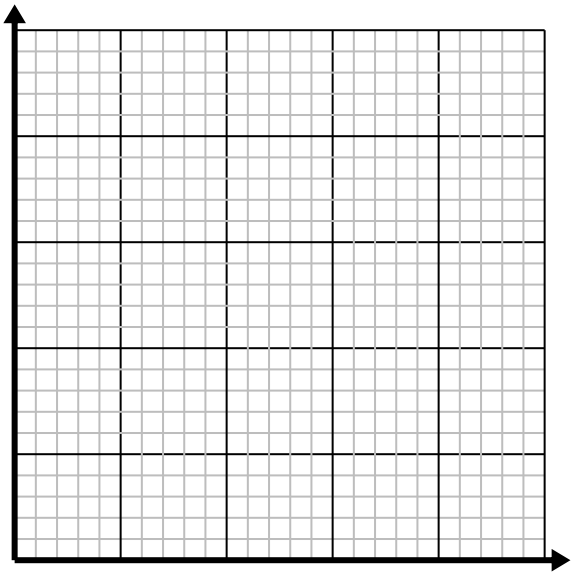

Every pound of meat costs $4.83.

Create a table showing the price for up to 5 pounds of meat, then plot the values on the coordinate plane.

4)

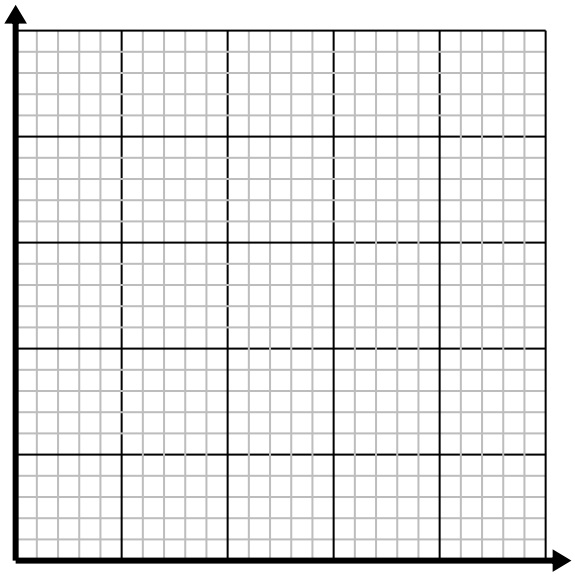

For every cup of flour 5 batches of cookies can be made.

Create a table showing the batches of cookies that can be made with up to 5 cups of flour, then plot the values on the coordinate plane.

1-4	75	50	25	0

Solve each problem.

1)

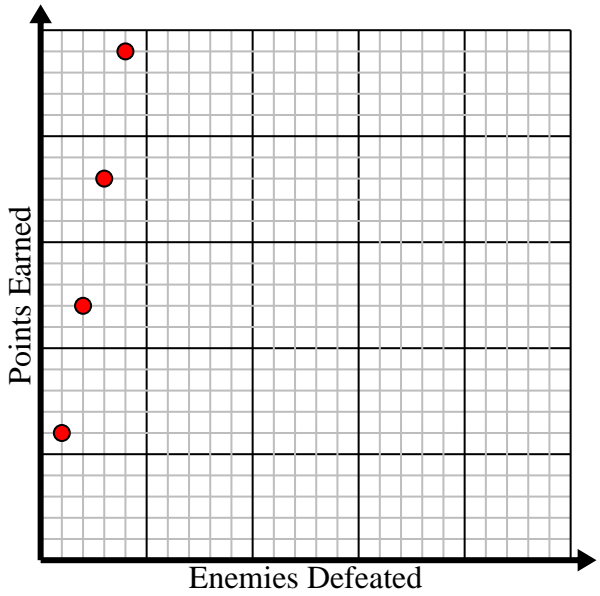

For every enemy defeated 6 points are earned.

Create a table showing the points earned for destroying up to 5 enemies, then plot the values on the coordinate plane.

Enemies Defeated	1	2	3	4	5
Points Earned	6	12	18	24	30

2)

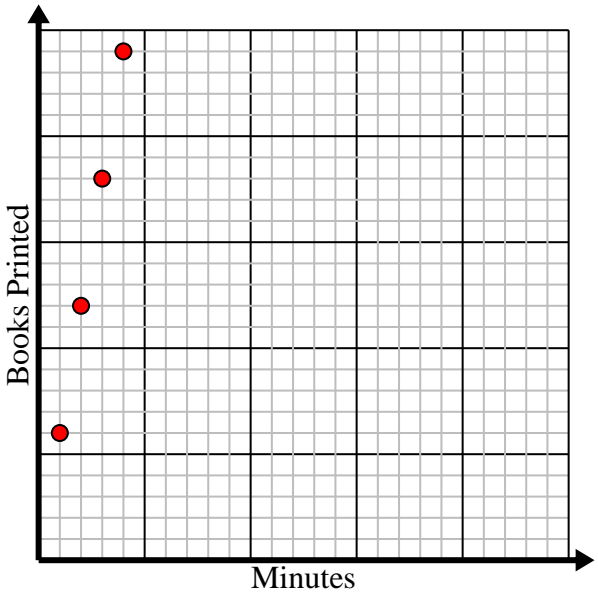

Every minute 6 books are printed.

Create a table showing the books printed over the course of 5 minutes, then plot the values on the coordinate plane.

Minutes	1	2	3	4	5
Books Printed	6	12	18	24	30

3)

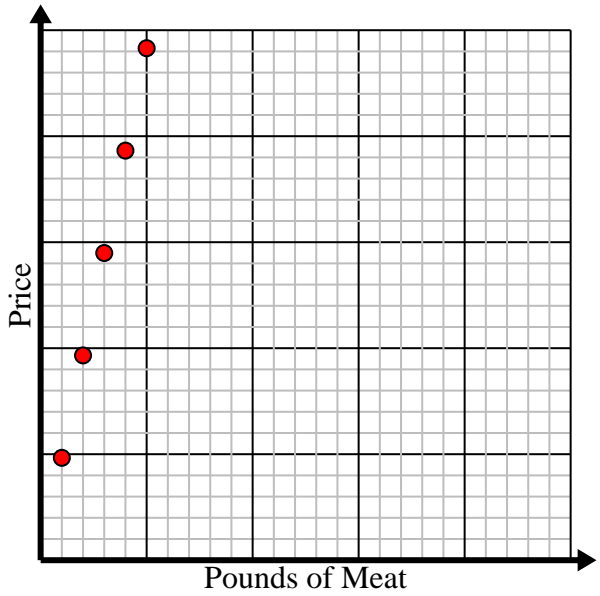

Every pound of meat costs $4.83.

Create a table showing the price for up to 5 pounds of meat, then plot the values on the coordinate plane.

Pounds of Meat	1	2	3	4	5
Price	4.83	9.66	14.49	19.32	24.15

4)

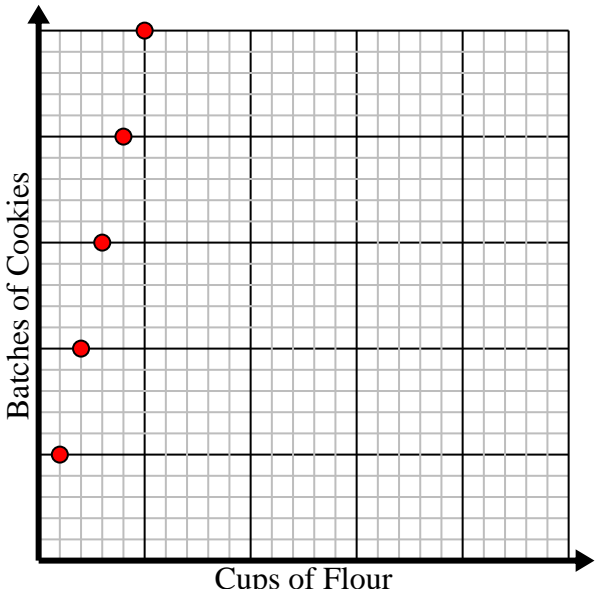

For every cup of flour 5 batches of cookies can be made.

Create a table showing the batches of cookies that can be made with up to 5 cups of flour, then plot the values on the coordinate plane.

Cups of Flour	1	2	3	4	5
Batches of Cookies	5	10	15	20	25

1-4	75	50	25	0

Solve each problem.

1)

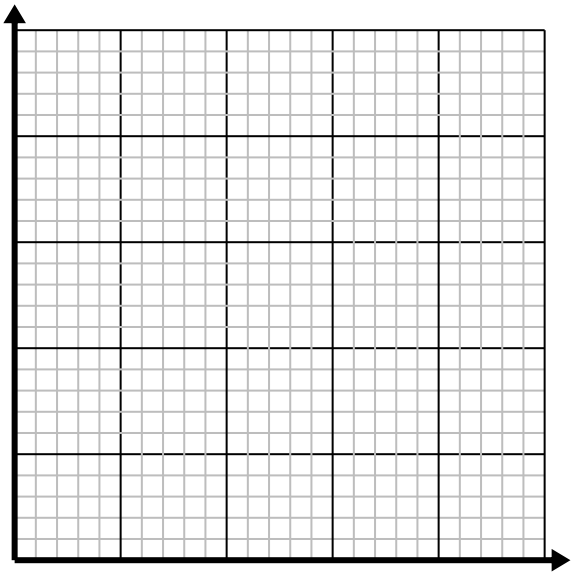

Every minute 4 books are printed.

Create a table showing the books printed over the course of 5 minutes, then plot the values on the coordinate plane.

2)

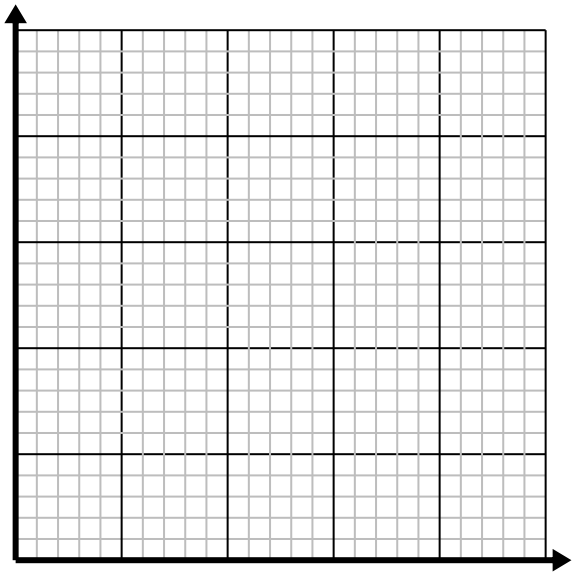

Every glass of lemonade requires 6 lemons.

Create a table showing the glasses of lemonade made using up to 5 lemons, then plot the values on the coordinate plane.

3)

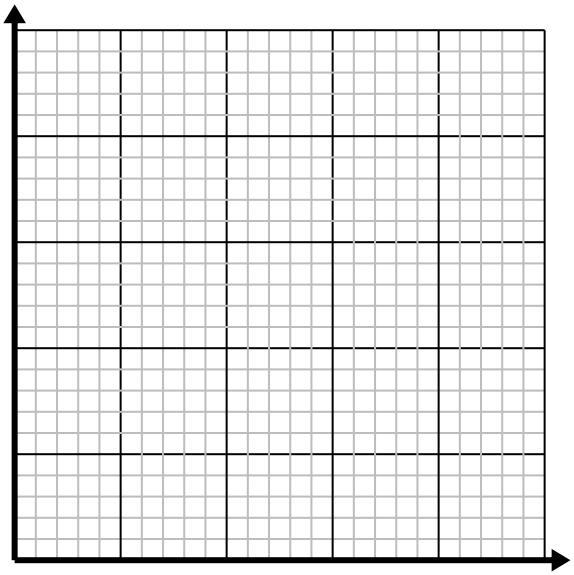

Every hour Henry walks 3 miles.

Create a table showing the miles travelled over the course of 5 hours, then plot the values on the coordinate plane.

4)

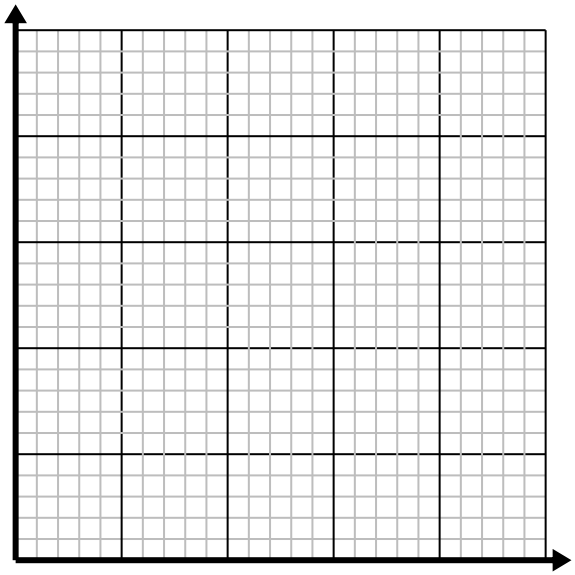

For every enemy defeated 5 points are earned.

Create a table showing the points earned for destroying up to 5 enemies, then plot the values on the coordinate plane.

1-4	75	50	25	0

Solve each problem.

1)

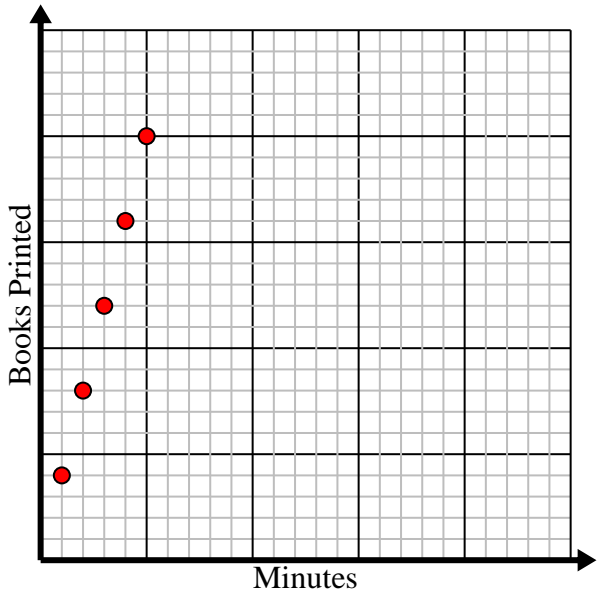

Every minute 4 books are printed.
Create a table showing the books printed over the course of 5 minutes, then plot the values on the coordinate plane.

Minutes	1	2	3	4	5
Books Printed	4	8	12	16	20

2)

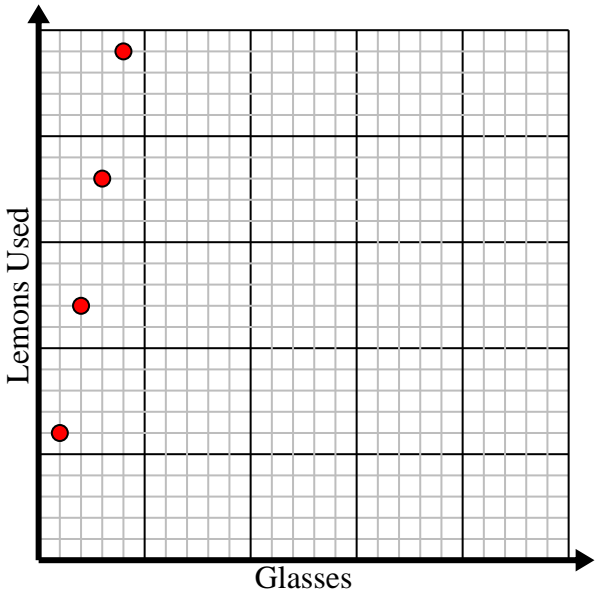

Every glass of lemonade requires 6 lemons.
Create a table showing the glasses of lemonade made using up to 5 lemons, then plot the values on the coordinate plane.

Glasses	1	2	3	4	5
Lemons Used	6	12	18	24	30

3)

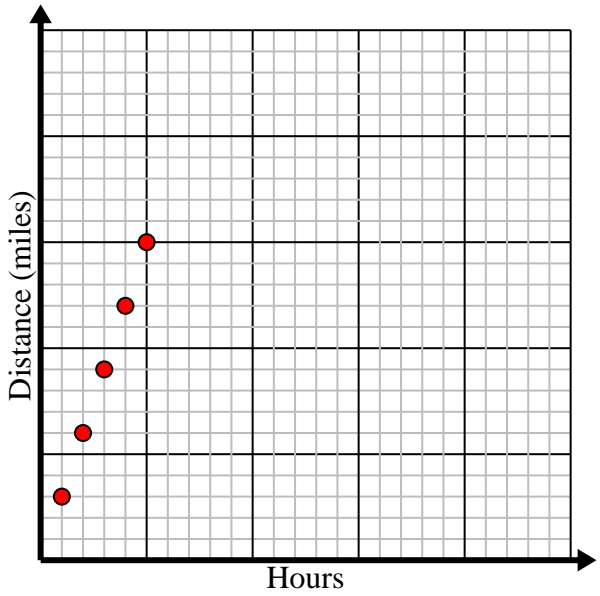

Every hour Henry walks 3 miles.
Create a table showing the miles travelled over the course of 5 hours, then plot the values on the coordinate plane.

Hours	1	2	3	4	5
Distance (miles)	3	6	9	12	15

4)

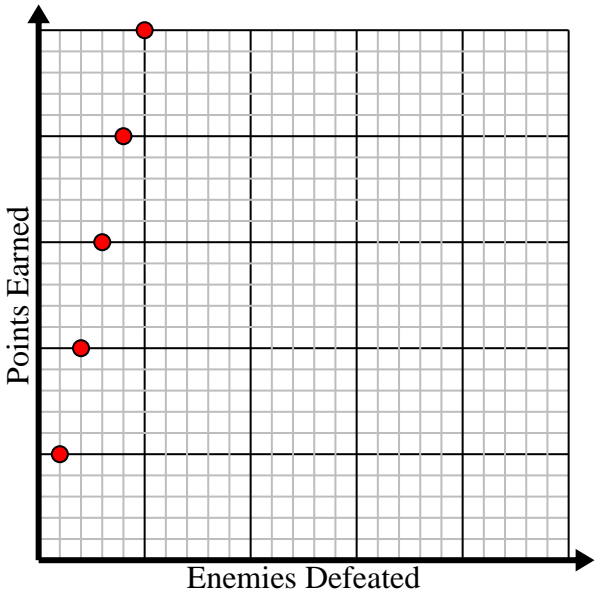

For every enemy defeated 5 points are earned.
Create a table showing the points earned for destroying up to 5 enemies, then plot the values on the coordinate plane.

Enemies Defeated	1	2	3	4	5
Points Earned	5	10	15	20	25

1-4	75	50	25	0

Solve each problem.

1)

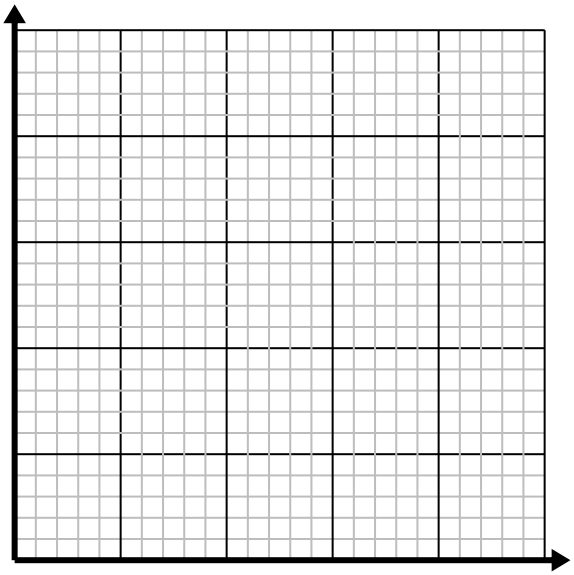

Every minute 3 books are printed.

Create a table showing the books printed over the course of 5 minutes, then plot the values on the coordinate plane.

2)

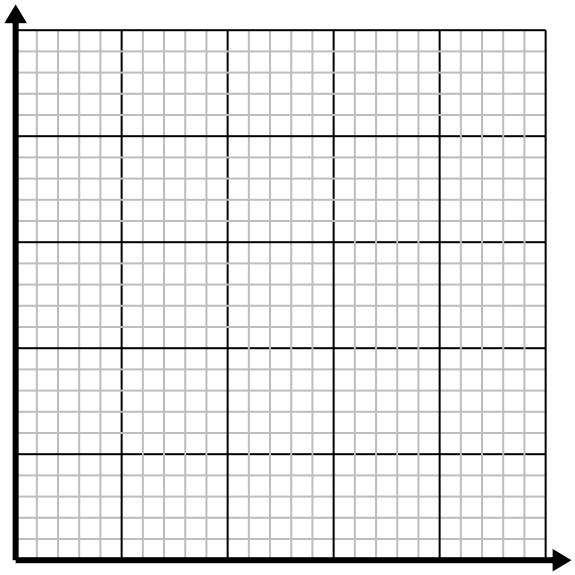

For every shirts made 6 buttons are used.

Create a table showing the buttons needed for making up to 5 shirts, then plot the values on the coordinate plane.

3)

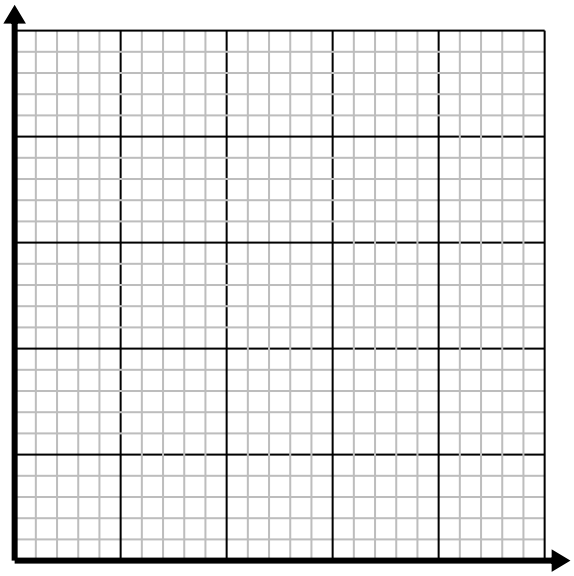

For every cup of flour 2 batches of cookies can be made.

Create a table showing the batches of cookies that can be made with up to 5 cups of flour, then plot the values on the coordinate plane.

4)

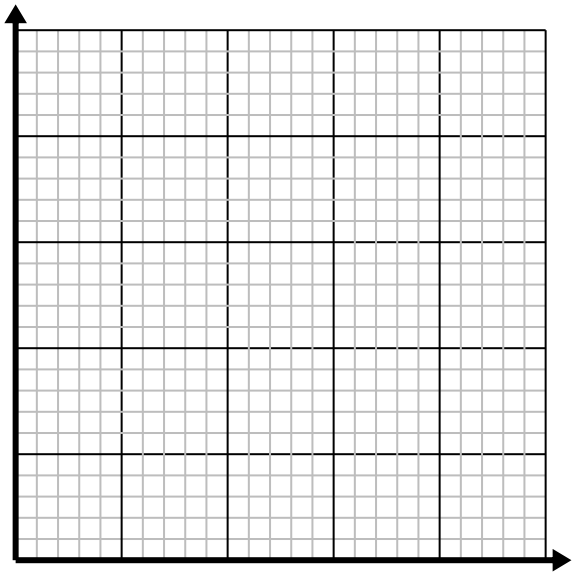

Every piece of chicken costs $2.00.

Create a table showing the price for up to 5 pieces of chicken, then plot the values on the coordinate plane.

Solve each problem.

1)

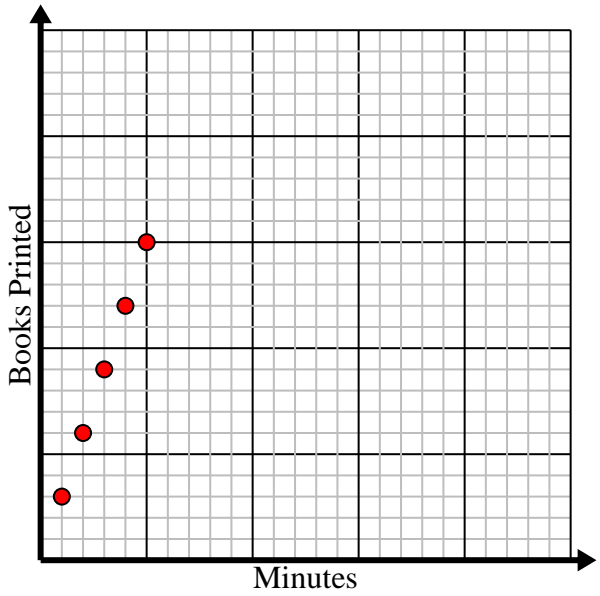

Every minute 3 books are printed.

Create a table showing the books printed over the course of 5 minutes, then plot the values on the coordinate plane.

Minutes	1	2	3	4	5
Books Printed	3	6	9	12	15

2)

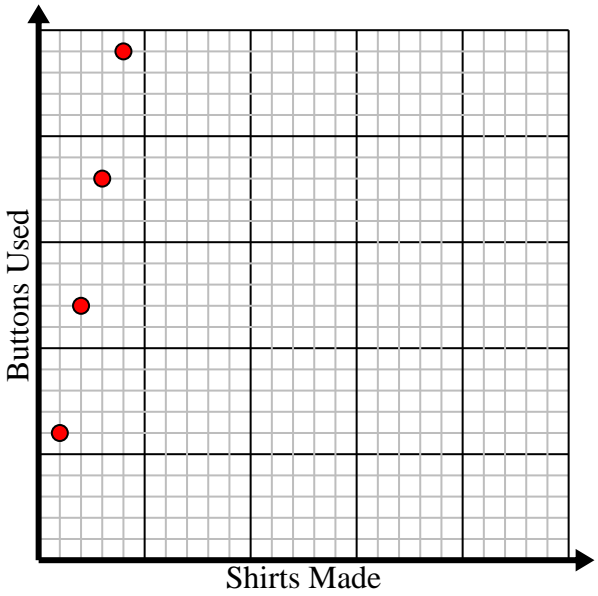

For every shirts made 6 buttons are used.

Create a table showing the buttons needed for making up to 5 shirts, then plot the values on the coordinate plane.

Shirts Made	1	2	3	4	5
Buttons Used	6	12	18	24	30

3)

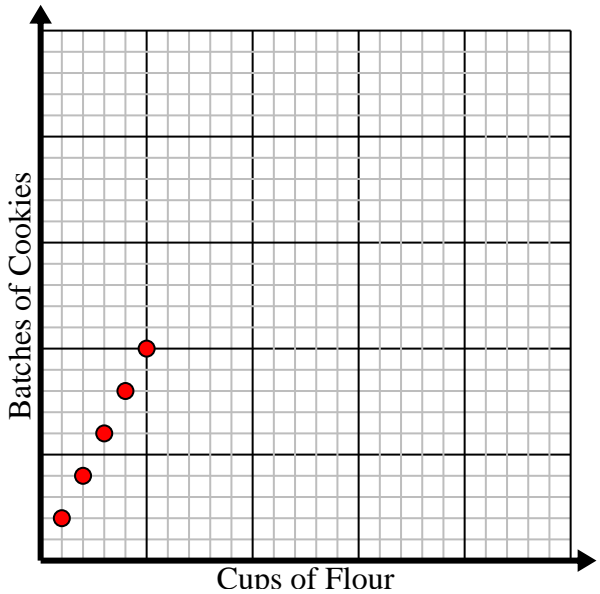

For every cup of flour 2 batches of cookies can be made.

Create a table showing the batches of cookies that can be made with up to 5 cups of flour, then plot the values on the coordinate plane.

Cups of Flour	1	2	3	4	5
Batches of Cookies	2	4	6	8	10

4)

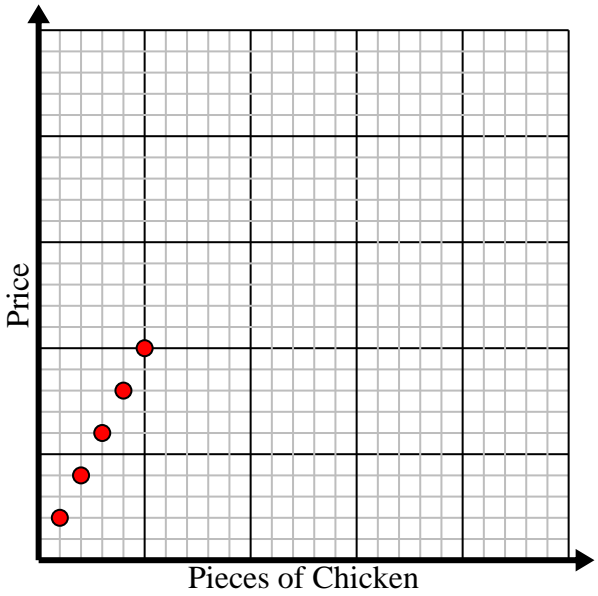

Every piece of chicken costs $2.00.

Create a table showing the price for up to 5 pieces of chicken, then plot the values on the coordinate plane.

Pieces of Chicken	1	2	3	4	5
Price	2	4	6	8	10

1-4	75	50	25	0

Solve each problem.

1)

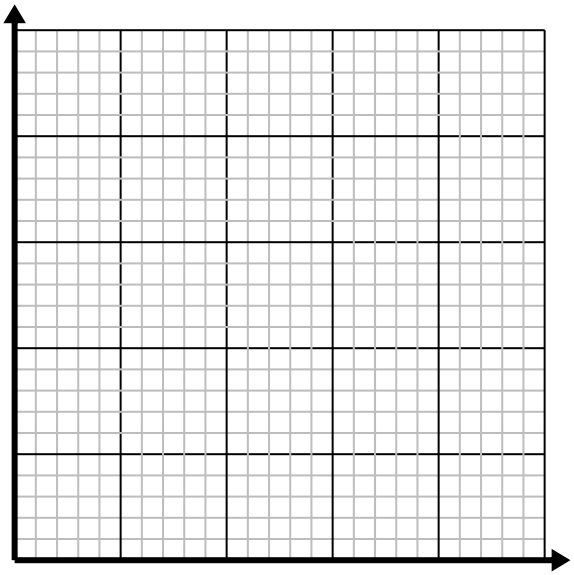

Every pound of meat costs $6.40.

Create a table showing the price for up to 5 pounds of meat, then plot the values on the coordinate plane.

2)

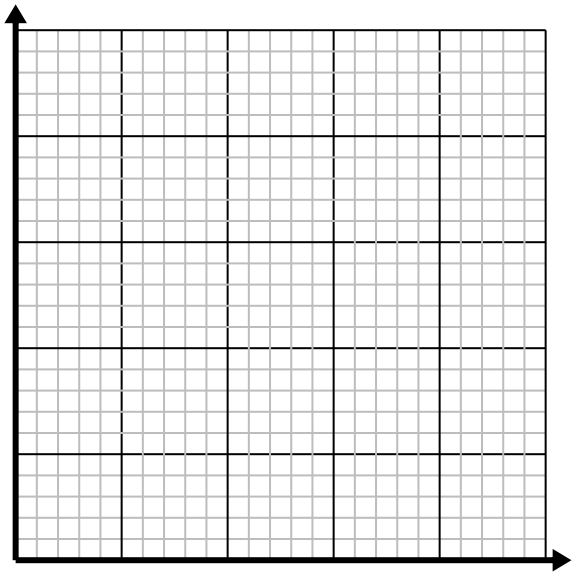

For every enemy defeated 3 points are earned.

Create a table showing the points earned for destroying up to 5 enemies, then plot the values on the coordinate plane.

3)

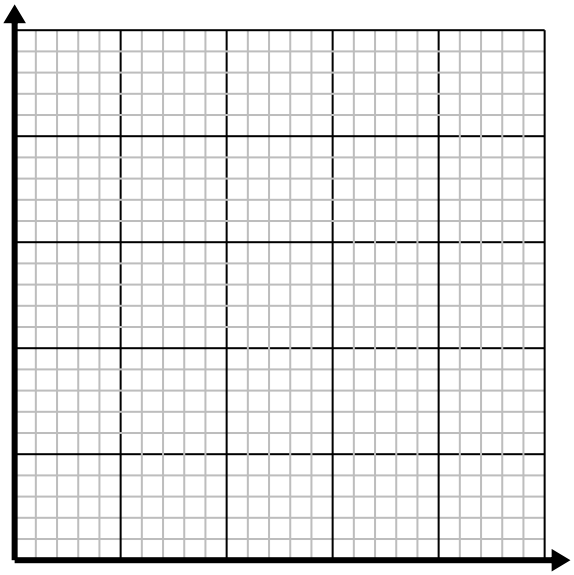

Every box of candy has 3 pieces of candy.

Create a table showing the pieces of candy in up to 5 boxes, then plot the values on the coordinate plane.

4)

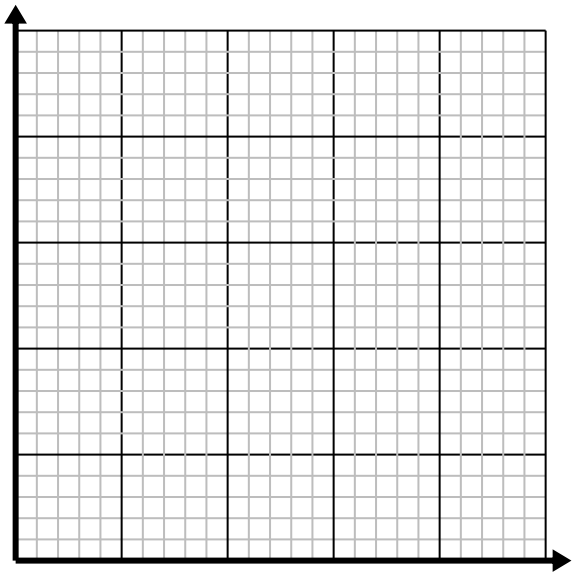

For every cup of flour 4 batches of cookies can be made.

Create a table showing the batches of cookies that can be made with up to 5 cups of flour, then plot the values on the coordinate plane.

1-4	75	50	25	0

Solve each problem.

1)

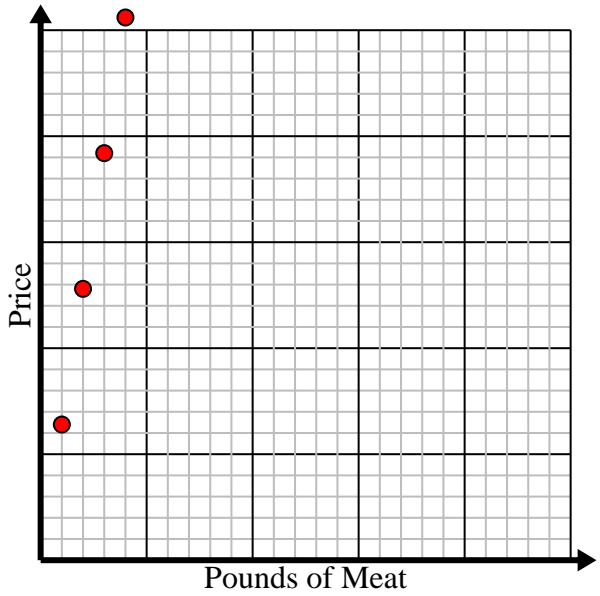

Every pound of meat costs $6.40.

Create a table showing the price for up to 5 pounds of meat, then plot the values on the coordinate plane.

Pounds of Meat	1	2	3	4	5
Price	6.4	12.8	19.2	25.6	32

2)

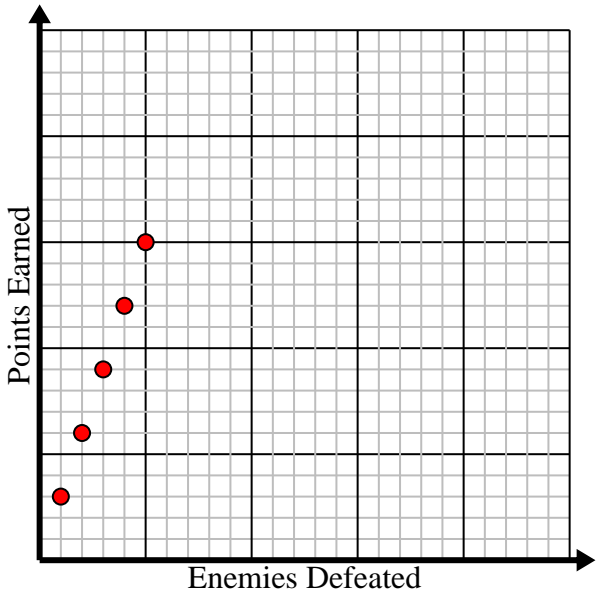

For every enemy defeated 3 points are earned.

Create a table showing the points earned for destroying up to 5 enemies, then plot the values on the coordinate plane.

Enemies Defeated	1	2	3	4	5
Points Earned	3	6	9	12	15

3)

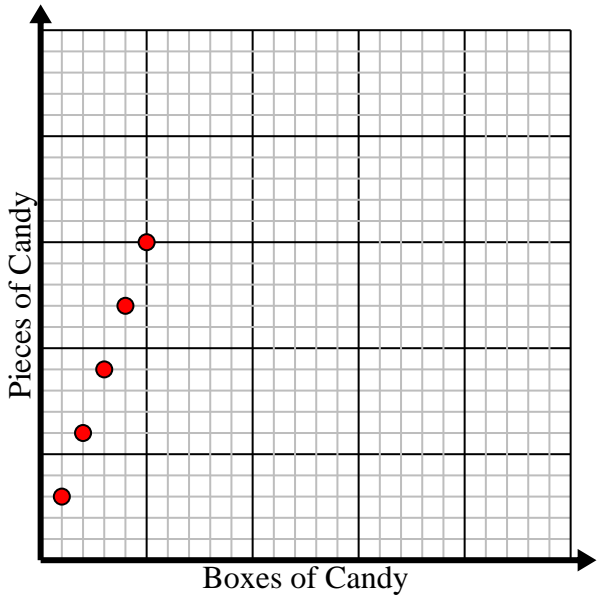

Every box of candy has 3 pieces of candy.

Create a table showing the pieces of candy in up to 5 boxes, then plot the values on the coordinate plane.

Boxes of Candy	1	2	3	4	5
Pieces of Candy	3	6	9	12	15

4)

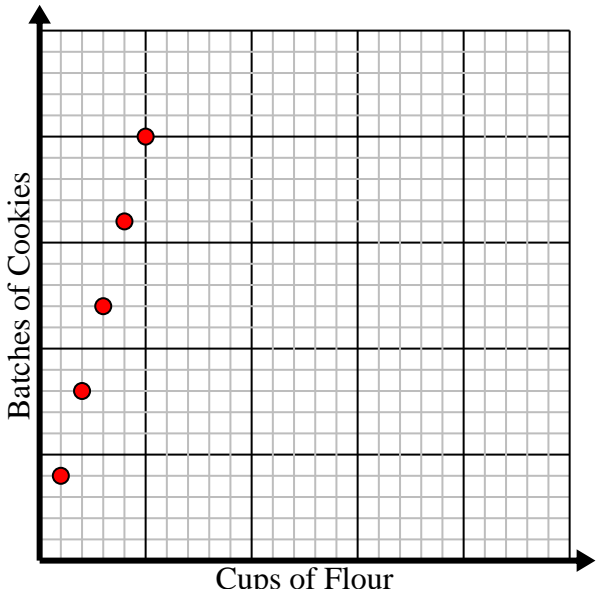

For every cup of flour 4 batches of cookies can be made.

Create a table showing the batches of cookies that can be made with up to 5 cups of flour, then plot the values on the coordinate plane.

Cups of Flour	1	2	3	4	5
Batches of Cookies	4	8	12	16	20

Solve each problem.

1)

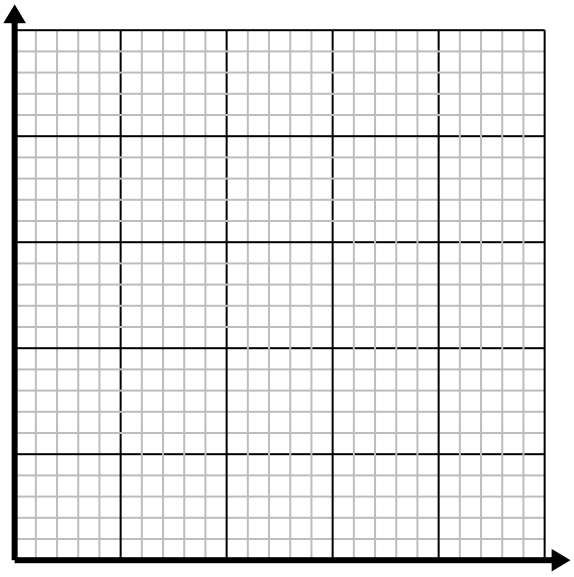

Every minute 2 books are printed.

Create a table showing the books printed over the course of 5 minutes, then plot the values on the coordinate plane.

2)

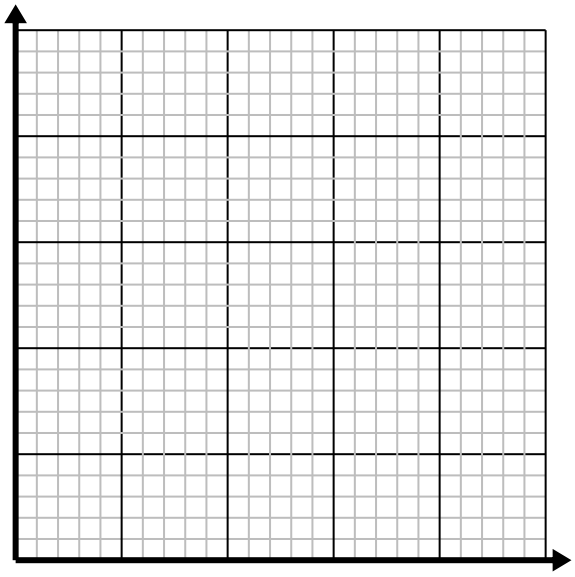

For every enemy defeated 5 points are earned.

Create a table showing the points earned for destroying up to 5 enemies, then plot the values on the coordinate plane.

3)

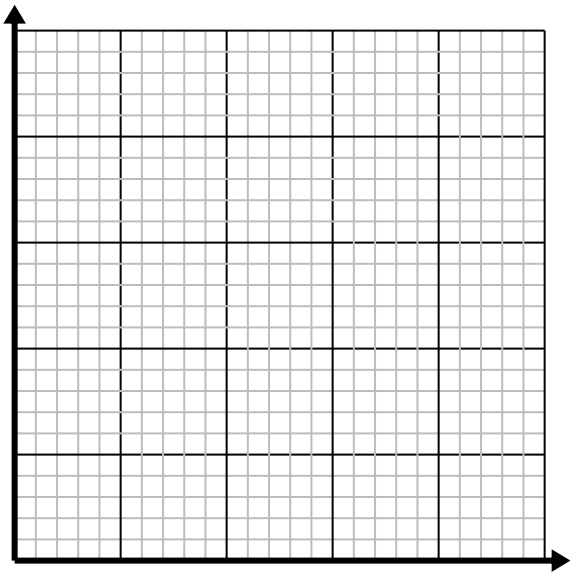

For every cup of flour 4 batches of cookies can be made.

Create a table showing the batches of cookies that can be made with up to 5 cups of flour, then plot the values on the coordinate plane.

4)

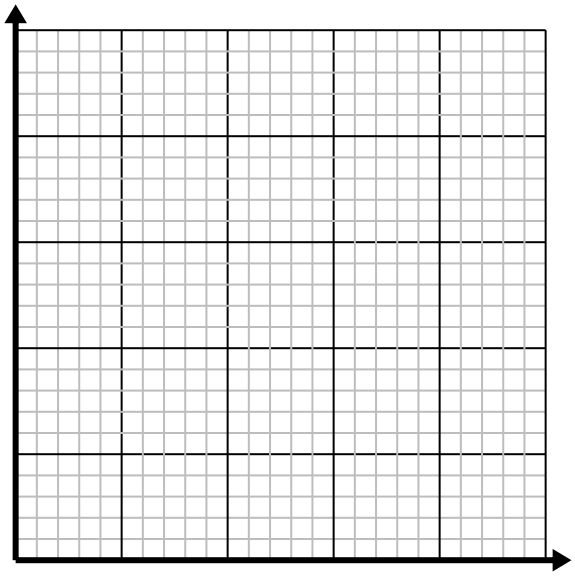

Every hour Ned walks 6 miles.

Create a table showing the miles travelled over the course of 5 hours, then plot the values on the coordinate plane.

1-4	75	50	25	0

Solve each problem.

1)

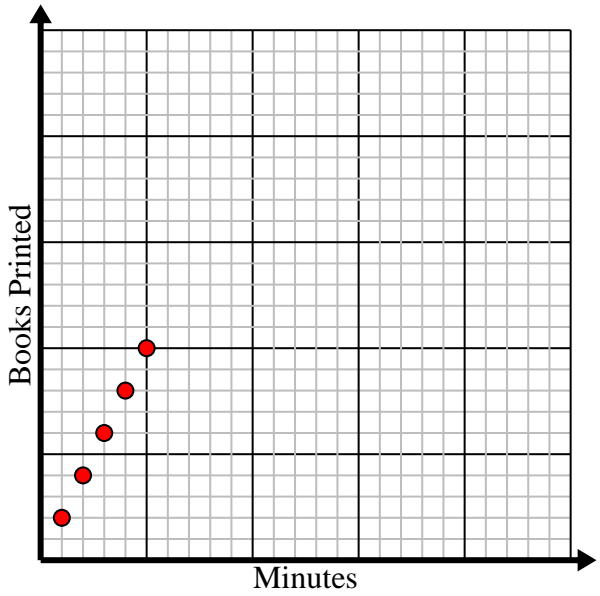

Every minute 2 books are printed.

Create a table showing the books printed over the course of 5 minutes, then plot the values on the coordinate plane.

Minutes	1	2	3	4	5
Books Printed	2	4	6	8	10

2)

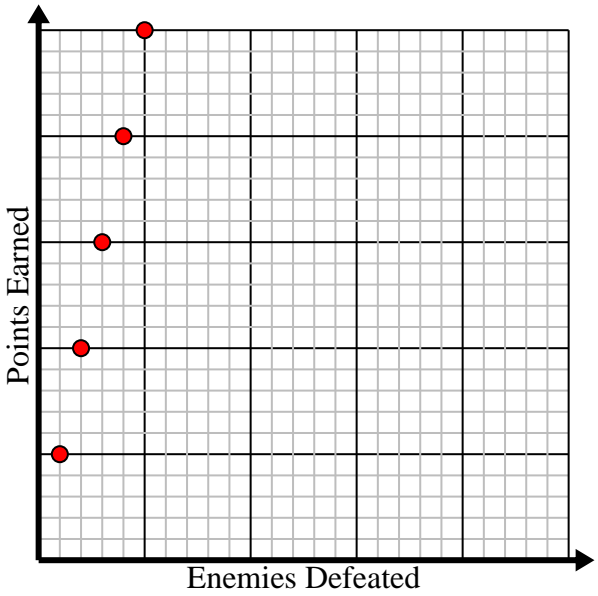

For every enemy defeated 5 points are earned.

Create a table showing the points earned for destroying up to 5 enemies, then plot the values on the coordinate plane.

Enemies Defeated	1	2	3	4	5
Points Earned	5	10	15	20	25

3)

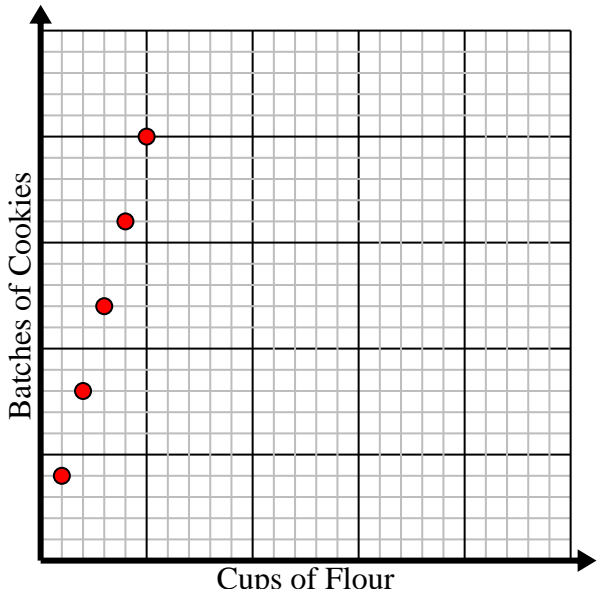

For every cup of flour 4 batches of cookies can be made.

Create a table showing the batches of cookies that can be made with up to 5 cups of flour, then plot the values on the coordinate plane.

Cups of Flour	1	2	3	4	5
Batches of Cookies	4	8	12	16	20

4)

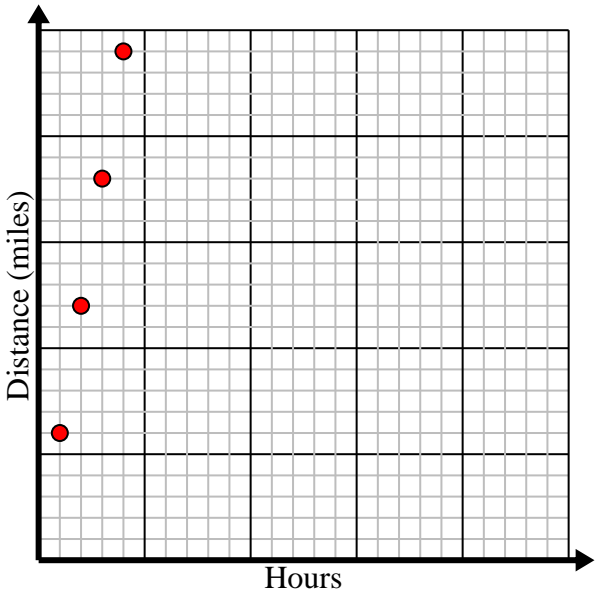

Every hour Ned walks 6 miles.

Create a table showing the miles travelled over the course of 5 hours, then plot the values on the coordinate plane.

Hours	1	2	3	4	5
Distance (miles)	6	12	18	24	30

1-4	75	50	25	0

Solve each problem.

1)

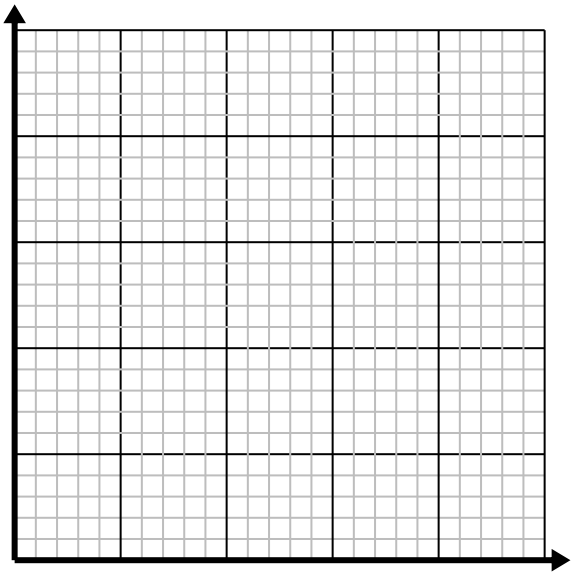

For every lawn mowed $4 are earned.

Create a table showing the money earned for mowing up to 5 lawns, then plot the values on the coordinate plane.

2)

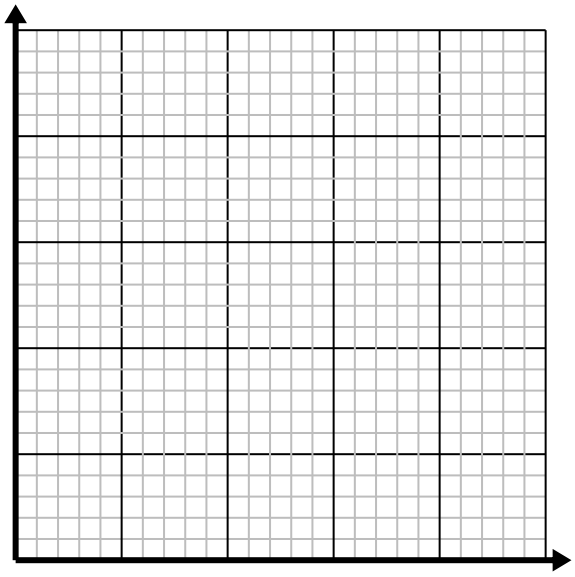

Every box of candy has 6 pieces of candy.

Create a table showing the pieces of candy in up to 5 boxes, then plot the values on the coordinate plane.

3)

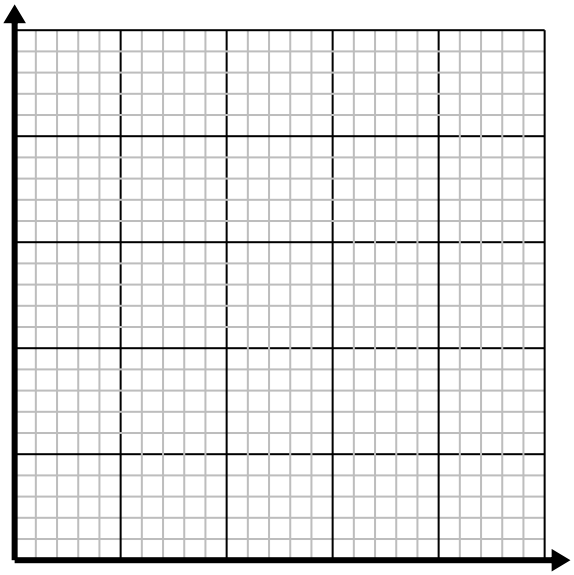

For every shirts made 5 buttons are used.

Create a table showing the buttons needed for making up to 5 shirts, then plot the values on the coordinate plane.

4)

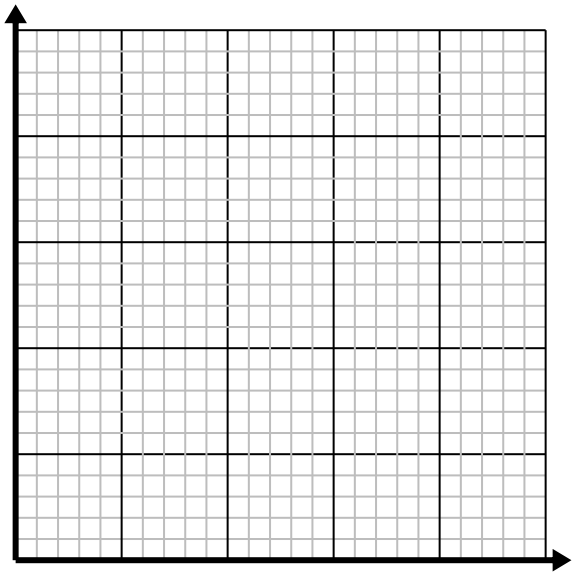

Every glass of lemonade requires 4 lemons.

Create a table showing the glasses of lemonade made using up to 5 lemons, then plot the values on the coordinate plane.

Solve each problem.

1)

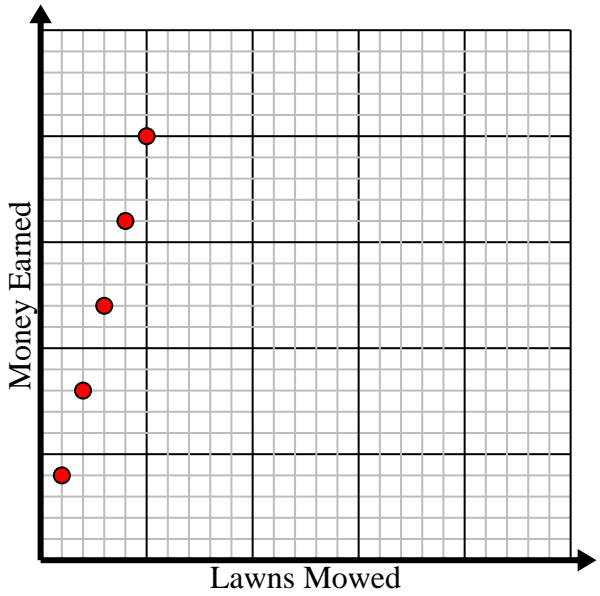

For every lawn mowed $4 are earned.

Create a table showing the money earned for mowing up to 5 lawns, then plot the values on the coordinate plane.

Lawns Mowed	1	2	3	4	5
Money Earned	4	8	12	16	20

2)

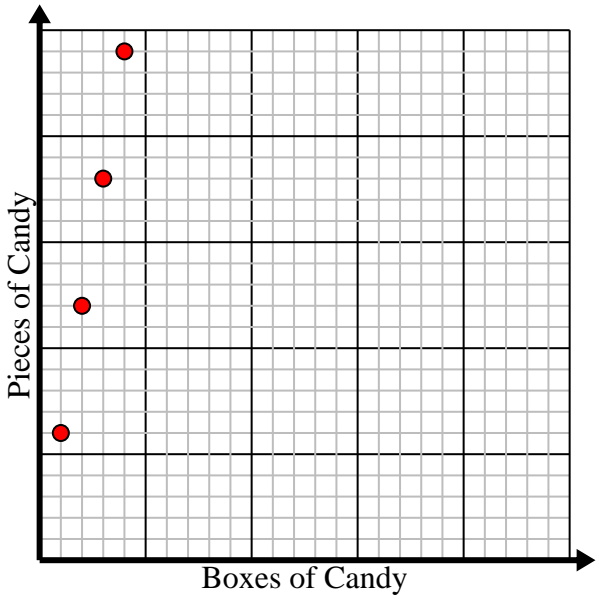

Every box of candy has 6 pieces of candy.

Create a table showing the pieces of candy in up to 5 boxes, then plot the values on the coordinate plane.

Boxes of Candy	1	2	3	4	5
Pieces of Candy	6	12	18	24	30

3)

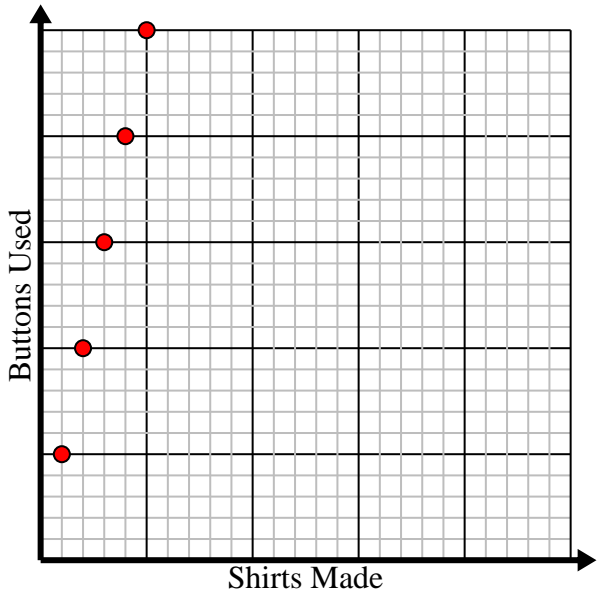

For every shirts made 5 buttons are used.

Create a table showing the buttons needed for making up to 5 shirts, then plot the values on the coordinate plane.

Shirts Made	1	2	3	4	5
Buttons Used	5	10	15	20	25

4)

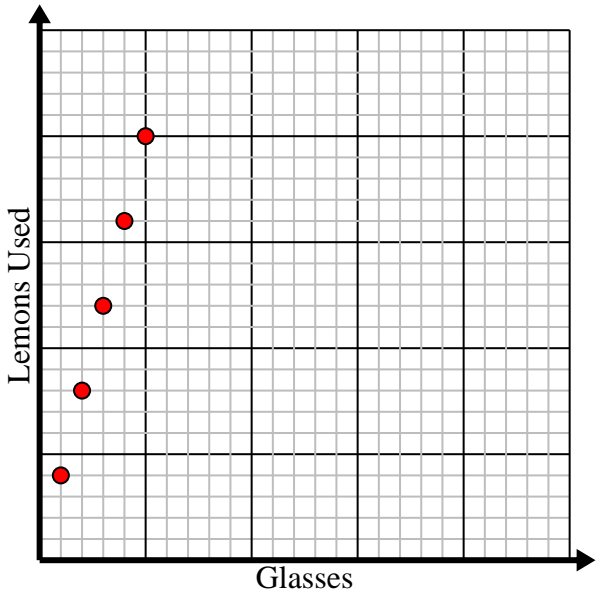

Every glass of lemonade requires 4 lemons.

Create a table showing the glasses of lemonade made using up to 5 lemons, then plot the values on the coordinate plane.

Glasses	1	2	3	4	5
Lemons Used	4	8	12	16	20

1-4	75	50	25	0